babyradio

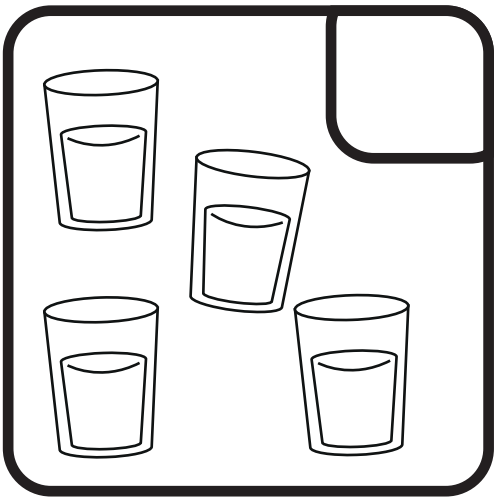

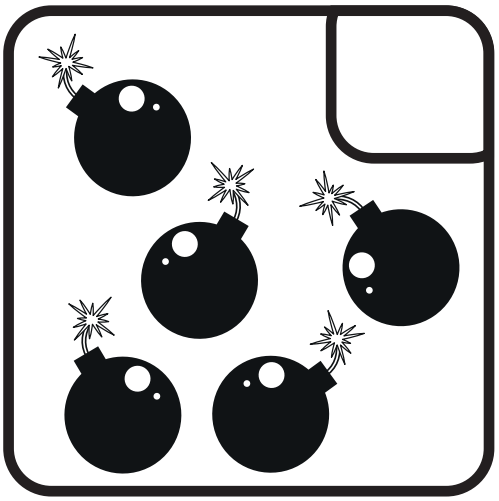

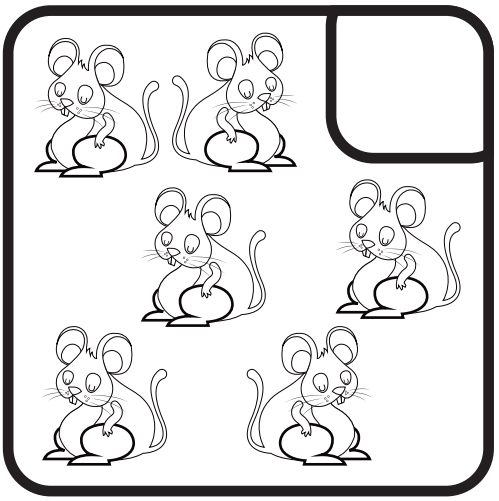

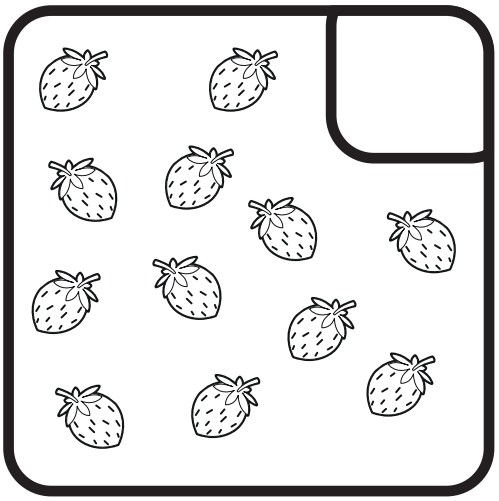

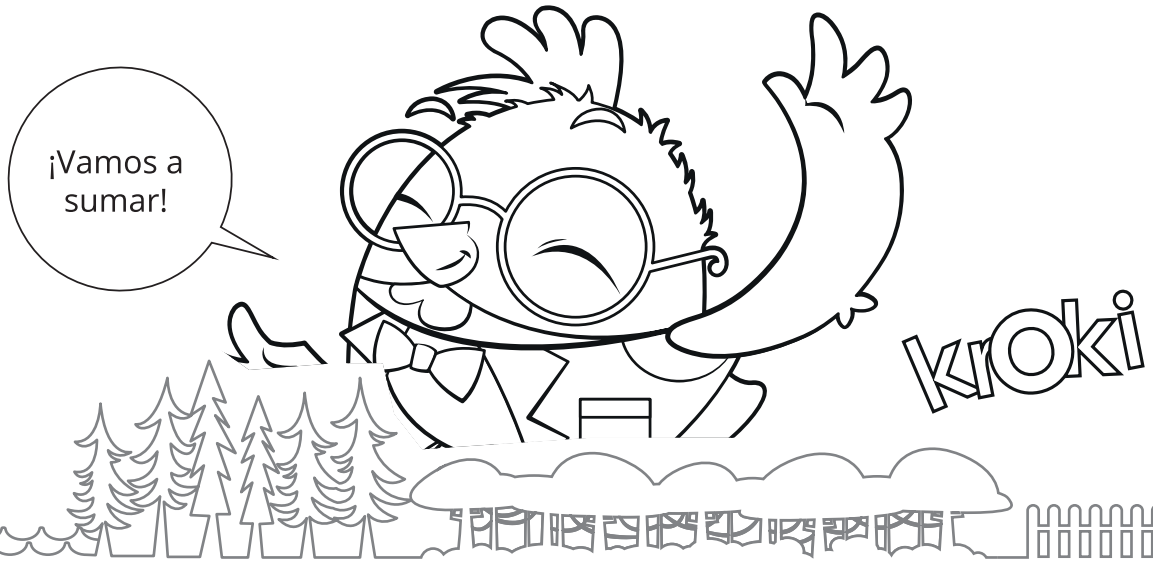

¿CUÁNTOS OBJETOS HAY EN CADA RECUADRO? ANOTA LA RESPUESTA EN LA ESQUINA SUPERIOR DERECHA.

© Baby Radio S.L. - www.babyradio.es